Name_____

AREA OF A TRAPEZOID #2

Directions: Find the area of each trapezoid. The formula to calculate the area of a trapezoid is *Area = ½(base 1 + base 2) x height.* Write your answer in the space provided.

1)

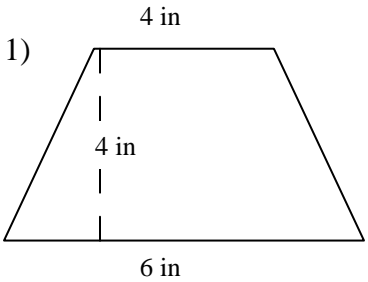

Area _____

2)

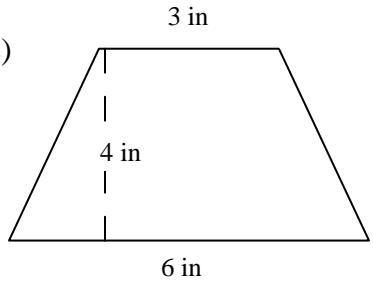

Area _____

3)

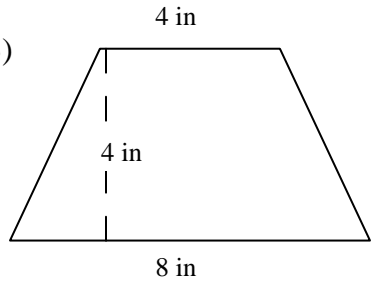

Area _____

4)

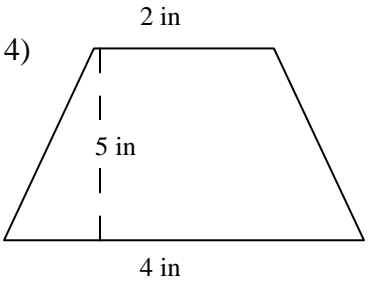

Area _____

5)

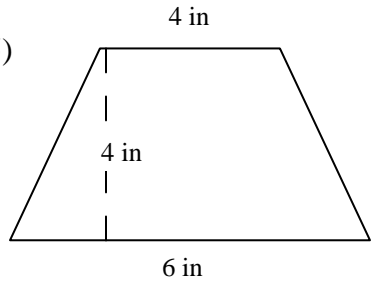

Area _____

6)

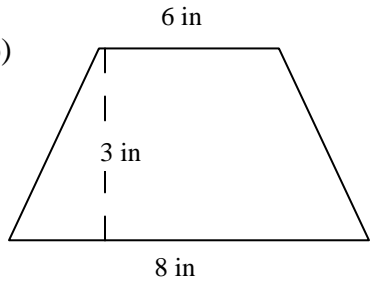

Area _____

7)

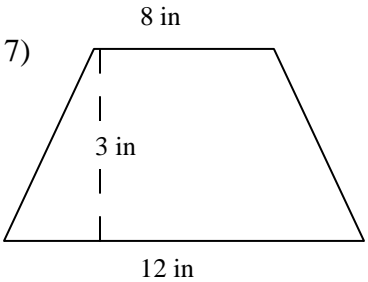

Area _____

8)

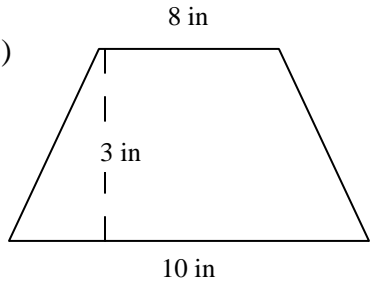

Area _____

9)

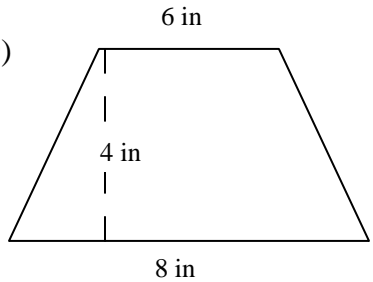

Area _____