Name_____

VOLUME OF A CYLINDER #2

Directions: Find the volume of each cylinder below. The formula for the volume of a cylinder is $V = \pi r^2 h$. The radius of the circle is represented by ***r*** and ***h*** stands for the height of the cylinder. Use *3.14* for π and round your answers to the nearest tenth. To get the radius, cut each *diameter* below in half.

1)

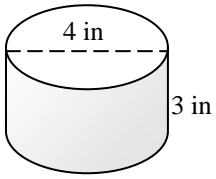

Volume = _____

2)

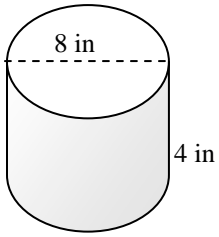

Volume = _____

3)

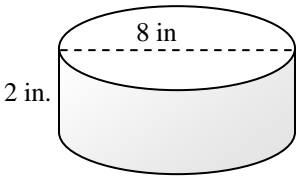

Volume = _____

4)

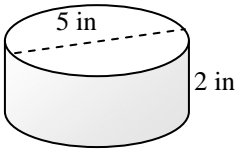

Volume = _____

5)

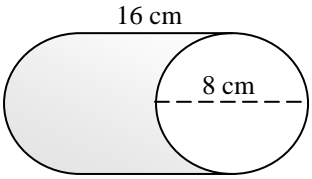

Volume = _____

6)

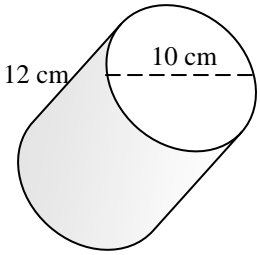

Volume = _____

7)

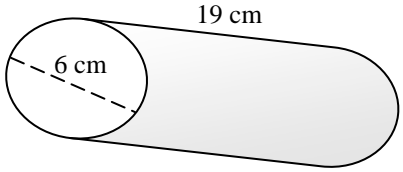

Volume = _____

8)

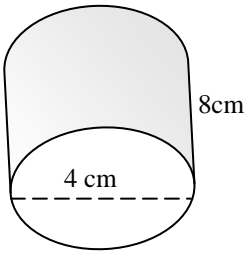

Volume = _____

9)

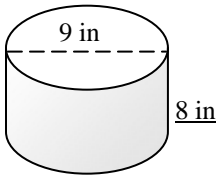

Volume = _____

10)

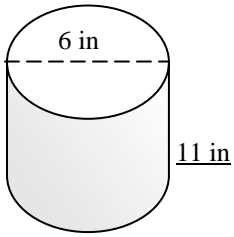

Volume = _____

11)

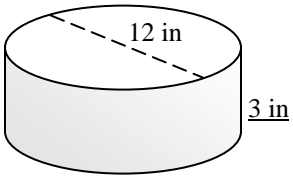

Volume = _____

12)

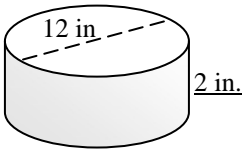

Volume = _____